Final assessment test (1st term)

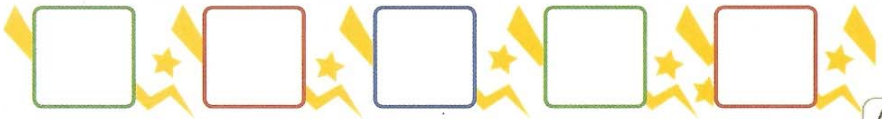

Flash cards

A

Write down the numbers or draw the pips on the dice.

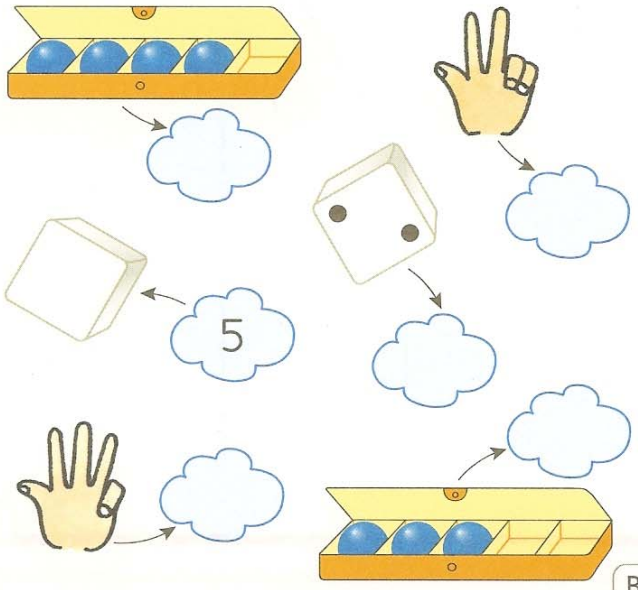

B

Write down the numbers or draw the birds.

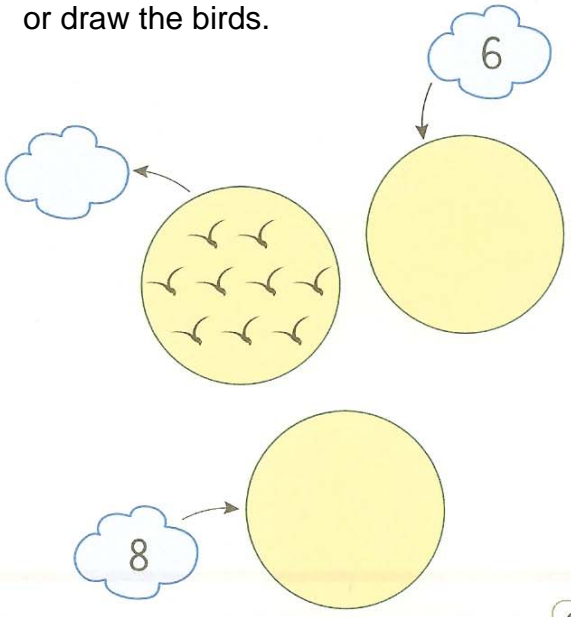

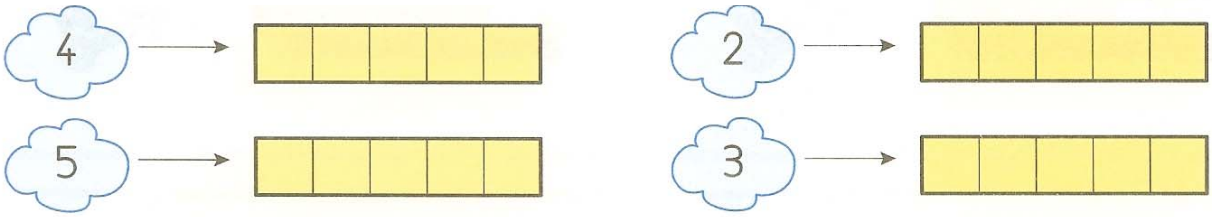

C

Draw the marbles and stick a lid only if the box is full.

D

Colour 7 fingers.

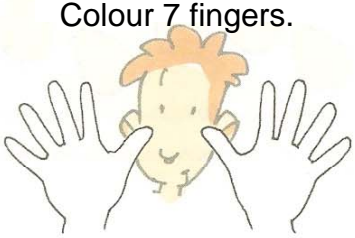

Colour 9 fingers.

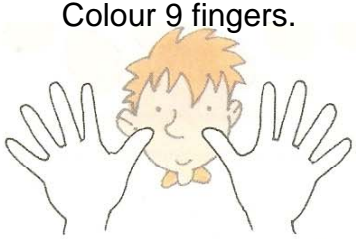

Colour 6 fingers.

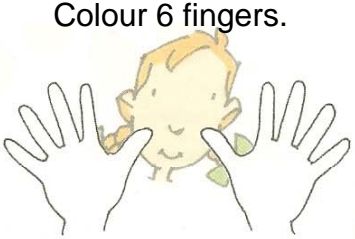

E

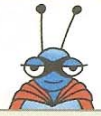

Calculate the sums.

2 + 1 = ... 0 + 2 = ... 3 + 2 = ...

2 + 2 = ... 1 + 3 = ... 1 + 4 = ...

F

Complete from memory.

1										11	12	13	14	15

G